Reflection

Name:	Class:	Date:

Mark	/ 8	%

1)

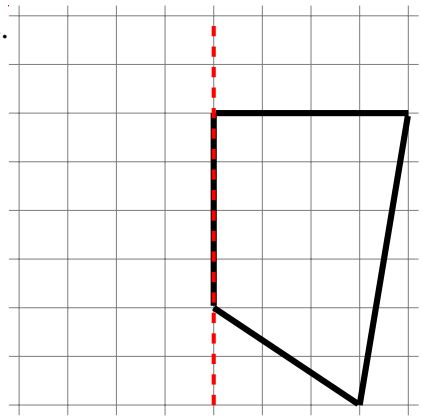

Reflect the shape in the dotted mirror line.

[1]

2)

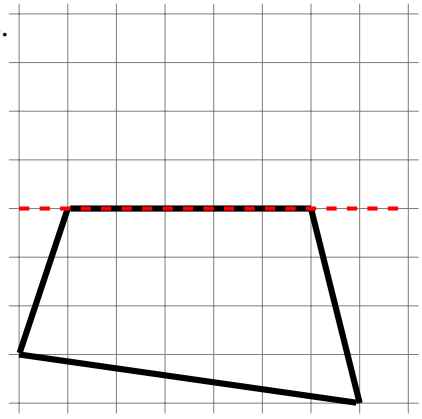

Reflect the shape in the dotted mirror line.

[1]

3)

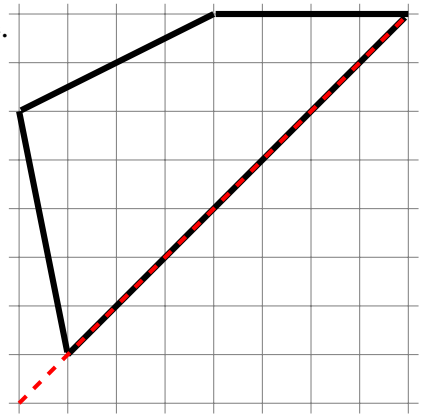

Reflect the shape in the dotted mirror line.

[1]

Copyright Mathster.com 2014. Licensed by Your School with permission to redistribute

4)

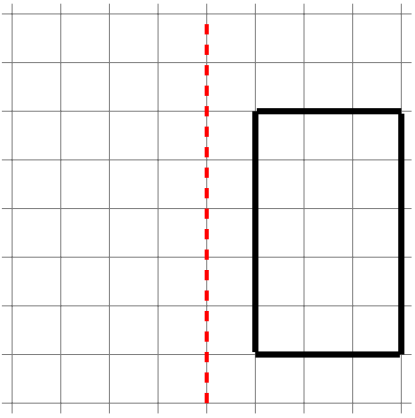

Reflect the shape in the dotted mirror line.

[1]

5)

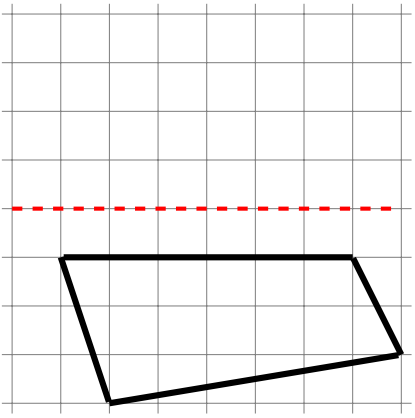

Reflect the shape in the dotted mirror line.

[1]

6)

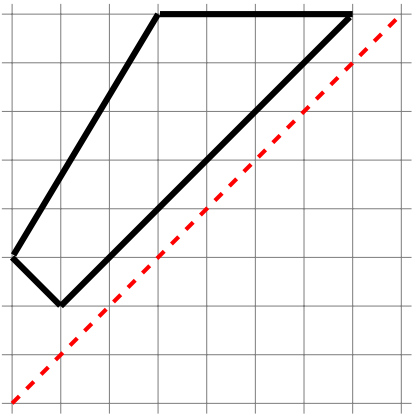

Reflect the shape in the dotted mirror line.

[1]

Copyright Mathster.com 2014. Licensed by Your School with permission to redistribute

7)

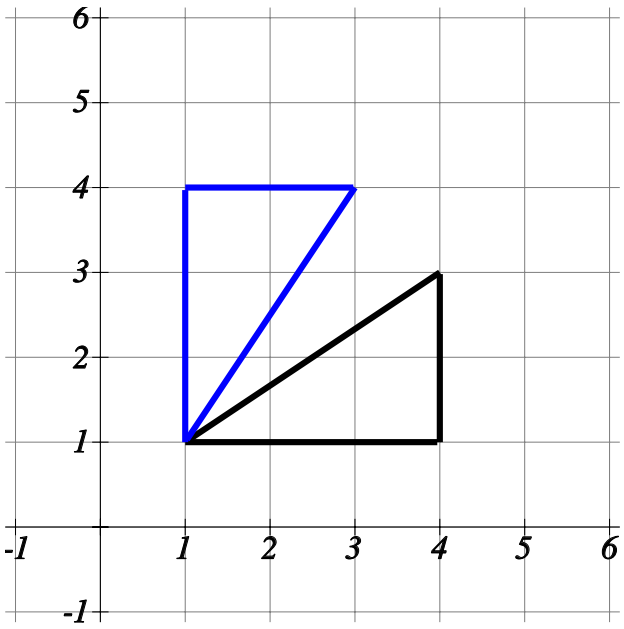

Draw the line of reflection that maps the object to its image.

[1]

8)

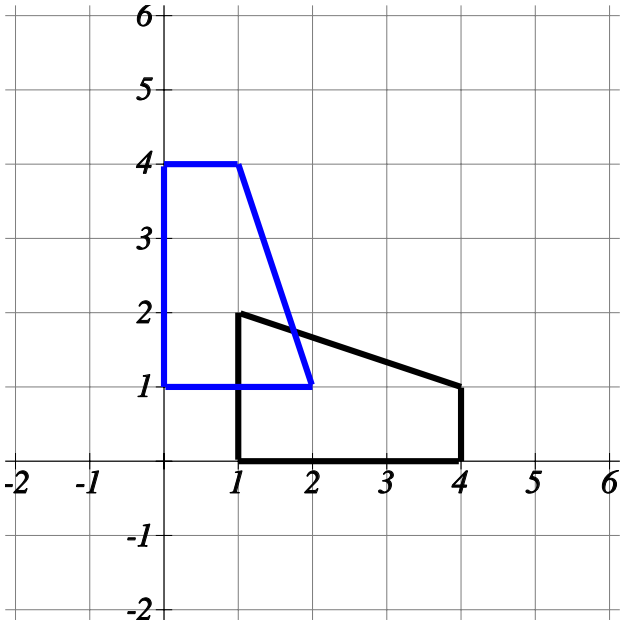

Draw the line of reflection that maps the object to its image.

[1]

Copyright Mathster.com 2014. Licensed by Your School with permission to redistribute

Solutions for the assessment Reflection

1)

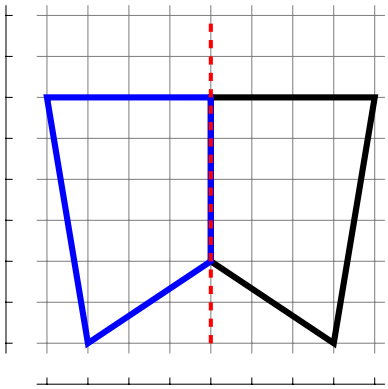

2)

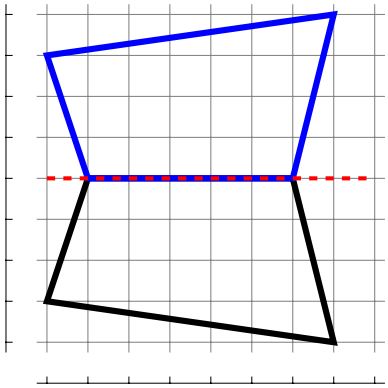

3)

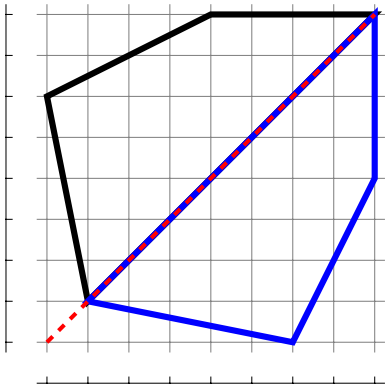

Copyright Mathster.com 2014. Licensed by Your School with permission to redistribute

4)

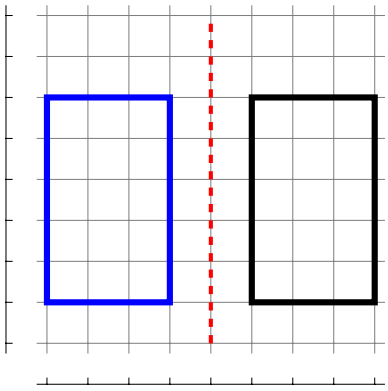

5)

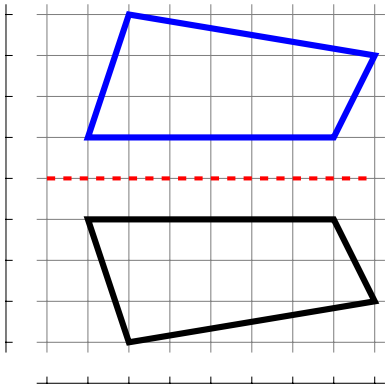

6)

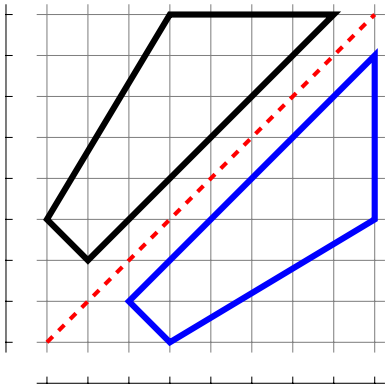

Copyright Mathster.com 2014. Licensed by Your School with permission to redistribute

7)

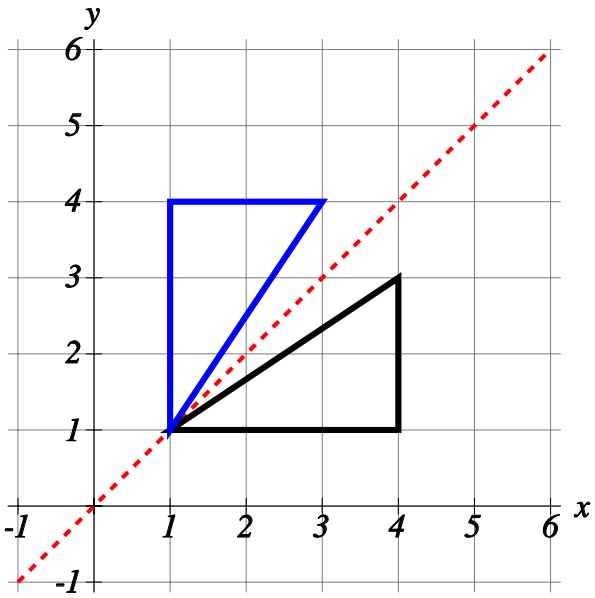

8)

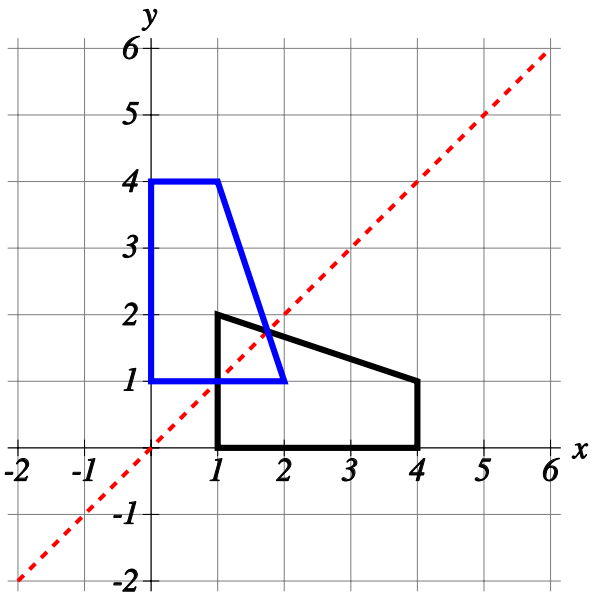

Copyright Mathster.com 2014. Licensed by Your School with permission to redistribute